PUNJAB PATWARI 2020

ONLY TODAY

SALE

50% Off

MOCK TEST

SECTIONAL TEST

E-BOOKS

WWW.GILLZMENTORTEST.COM

SUBSCRIBE NOW

MISSION PATWARI 2020

SUBSCRIBE OUR CHANNEL

Fiureg Counting and logical Venn diagram Questions for SSC Exams

Direction (1-4); How many triangles are there in the given figure?

Q1.

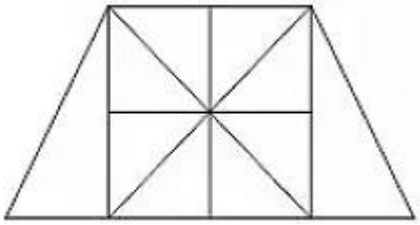

(a) 16
(b) 18
(c) 20
(d) 24

Q2.

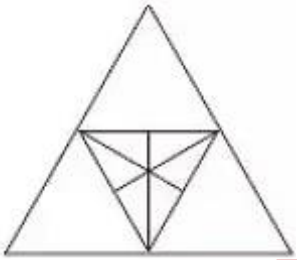

SUBSCRIBE NOW
MISSION PATWARI 2020

(a) 16
(b) 18
(c) 19
(d) 20

Q3.

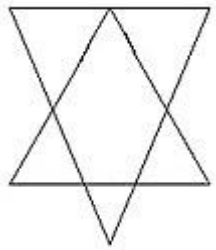

(a) 6
(b) 7
(c) 8
(d) 10

Q4.

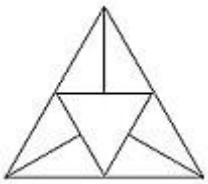

(a) 10
(b) 11
(c) 12
(d) 14

SUBSCRIBE NOW
MISSION PATWARI 2020

Q5.

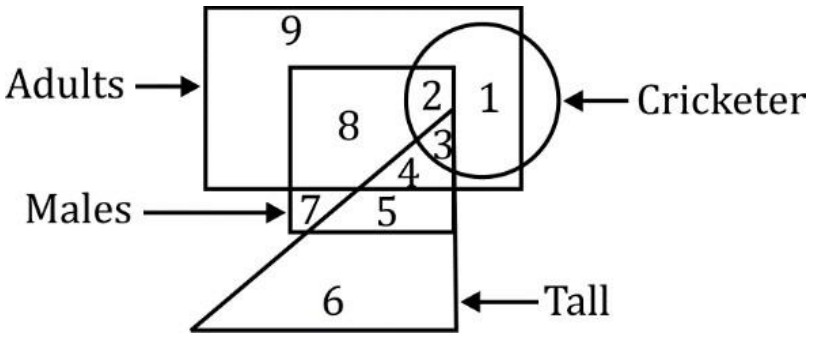

In the given figure, which number represents male cricketers who are adults but are not tall?

(a) 3
(b) 2
(c) 8
(d) 4

Q6.

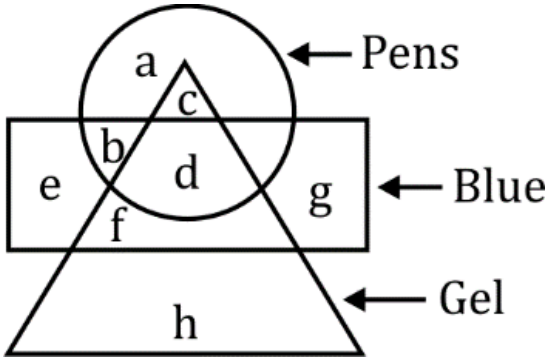

In the given figure, which alphabet represents gel pens which are not blue?

(a) c
(b) d
(c) h
(d) b

SUBSCRIBE NOW
MISSION PATWARI 2020

Q7.

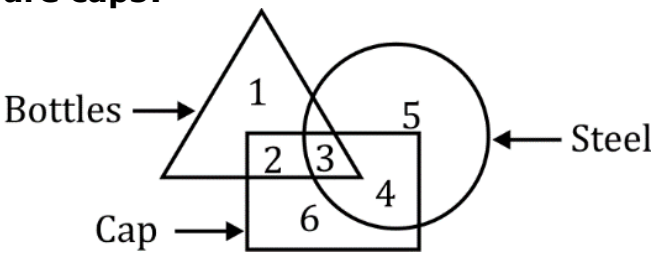

In the given figure, which number represents steel bottles which are caps?

(a) 2
(b) 4
(c) 3
(d) 6

Q8.

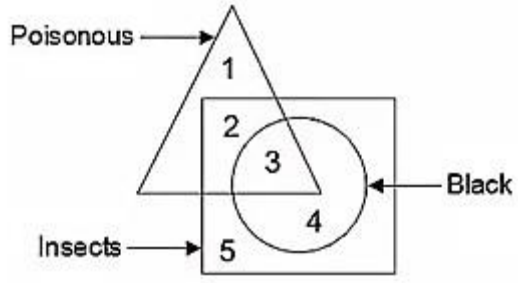

In the given, which number represents poisonous insects which are not black?

(a) 2
(b) 3
(c) 4
(d) 5

SUBSCRIBE NOW
MISSION PATWARI 2020

Q9.

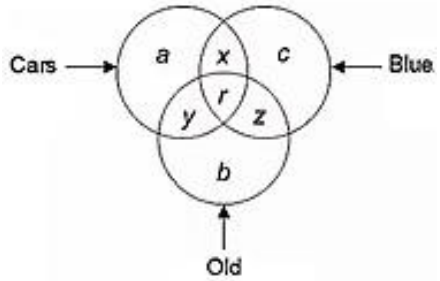

In the given figure, which alphabet/alphabets represent old cars?

(a) y and r
(b) y
(c) a, y and b
(d) a and b

Q10.

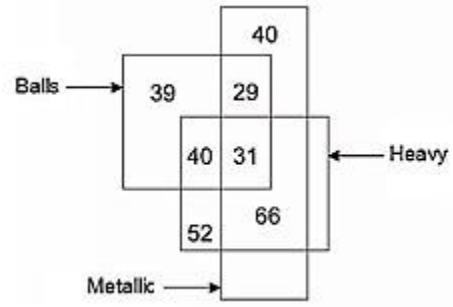

In the given figure, how many metallic balls are also heavy?

(a) 97
(b) 71
(c) 31
(d) 66

SUBSCRIBE NOW
MISSION PATWARI 2020

Solutions:

S1. Ans. (c);
Sol.
20 triangles

S2. Ans. (d);
Sol.
20 triangles

S3. Ans. (b);
Sol.
7 triangles

S4. Ans. (b);
Sol.
11 triangles

S5. Ans. (b);
Sol.
'2' represents male cricketers who are adults but are not tall.

SUBSCRIBE NOW

MISSION PATWARI 2020

S6. Ans. (a);
Sol.
'C' represents gel pens which are not blue

S7. Ans. (c);
Sol.
'3' represents steel bottles which are caps

S8. Ans. (a);
Sol.
2 represents poisonous insects which are not black.

S9. Ans. (a);
Sol.
y and r represent old cars.

S10. Ans. (c);
Sol.
31 metallic balls are heavy.

SUBSCRIBE NOW

MISSION PATWARI 2020

PUNJAB PATWARI 2020

ONLY TODAY

SALE

50% Off

MOCK TEST

SECTIONAL TEST

E-BOOKS

WWW.GILLZMENTORTEST.COM

SUBSCRIBE NOW

MISSION PATWARI 2020

SUBSCRIBE OUR CHANNEL